INPUT-OUTPUT TABLES

3-5

PRINT & DIGITAL

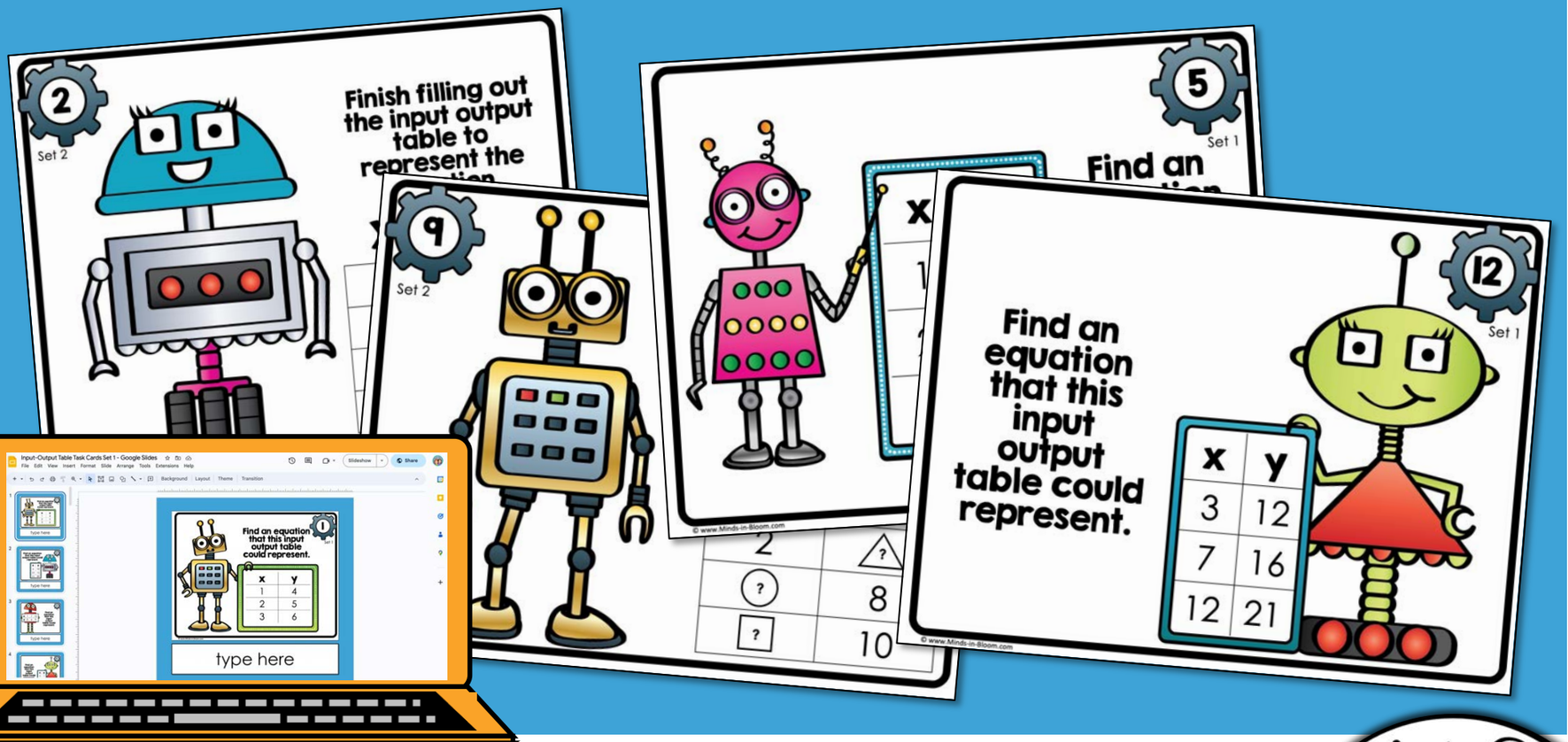

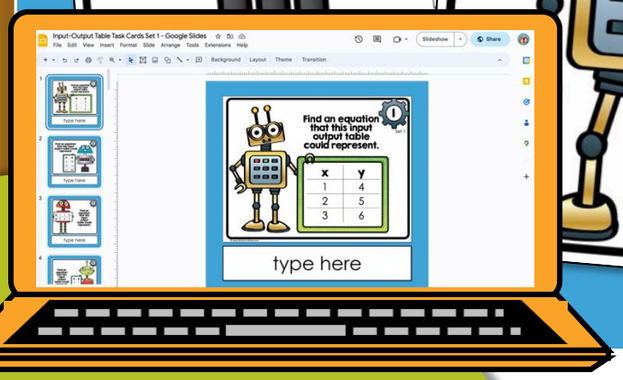

GOOGLE SLIDES ACTIVITY

64 MATH TASK CARDS

Minds in Bloom

PRINT & GO

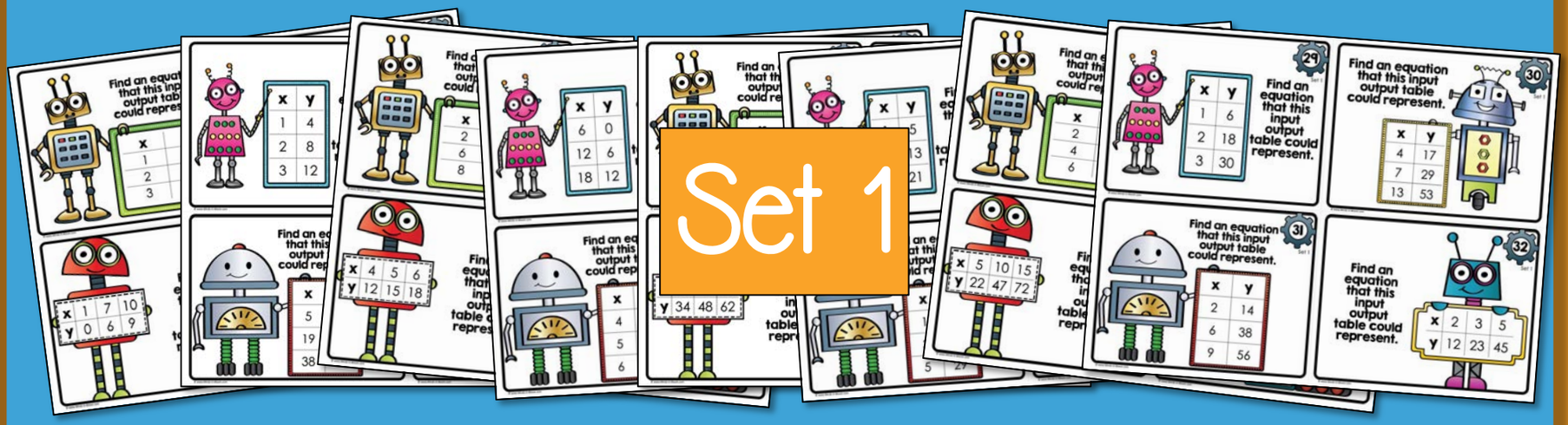

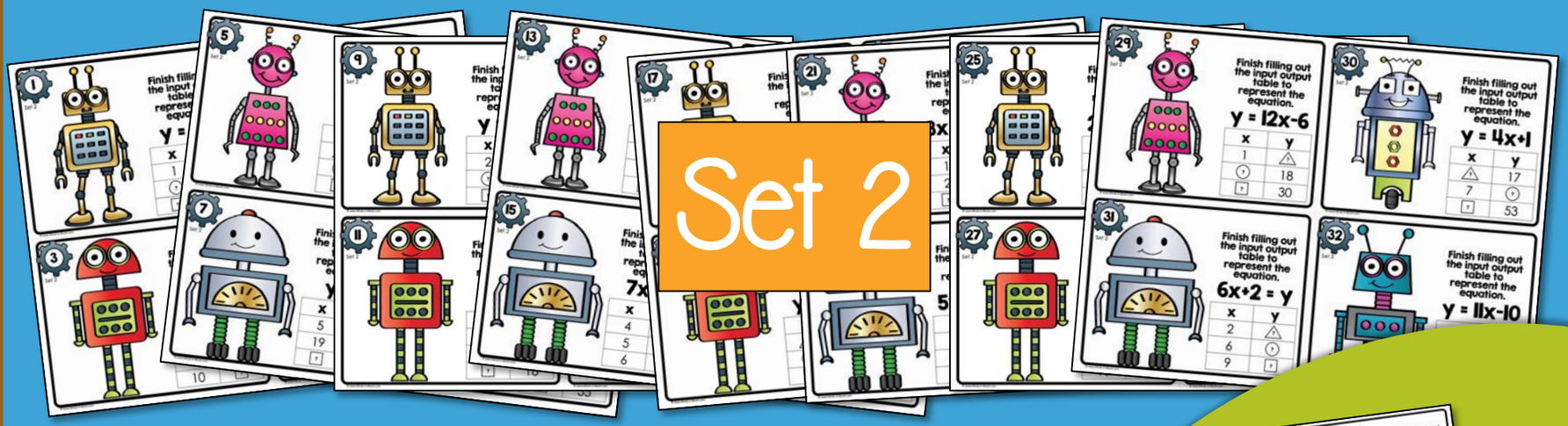

Also available in Black & White

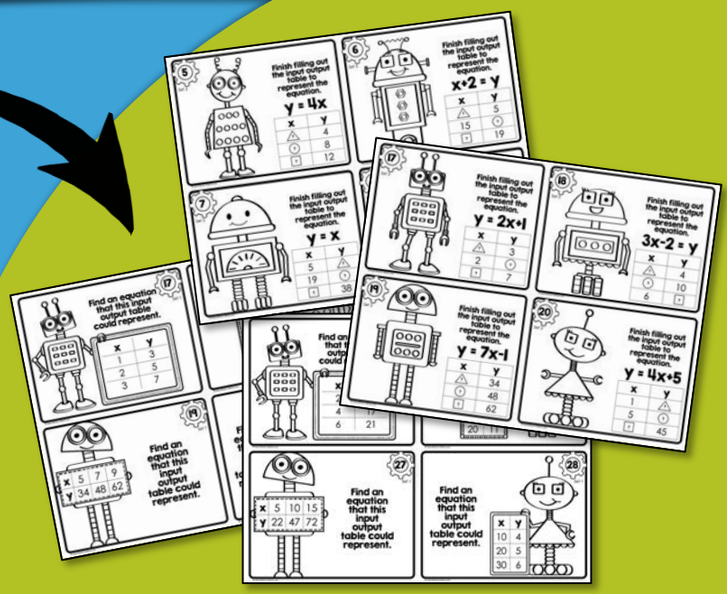

DIGITAL OPTIONS

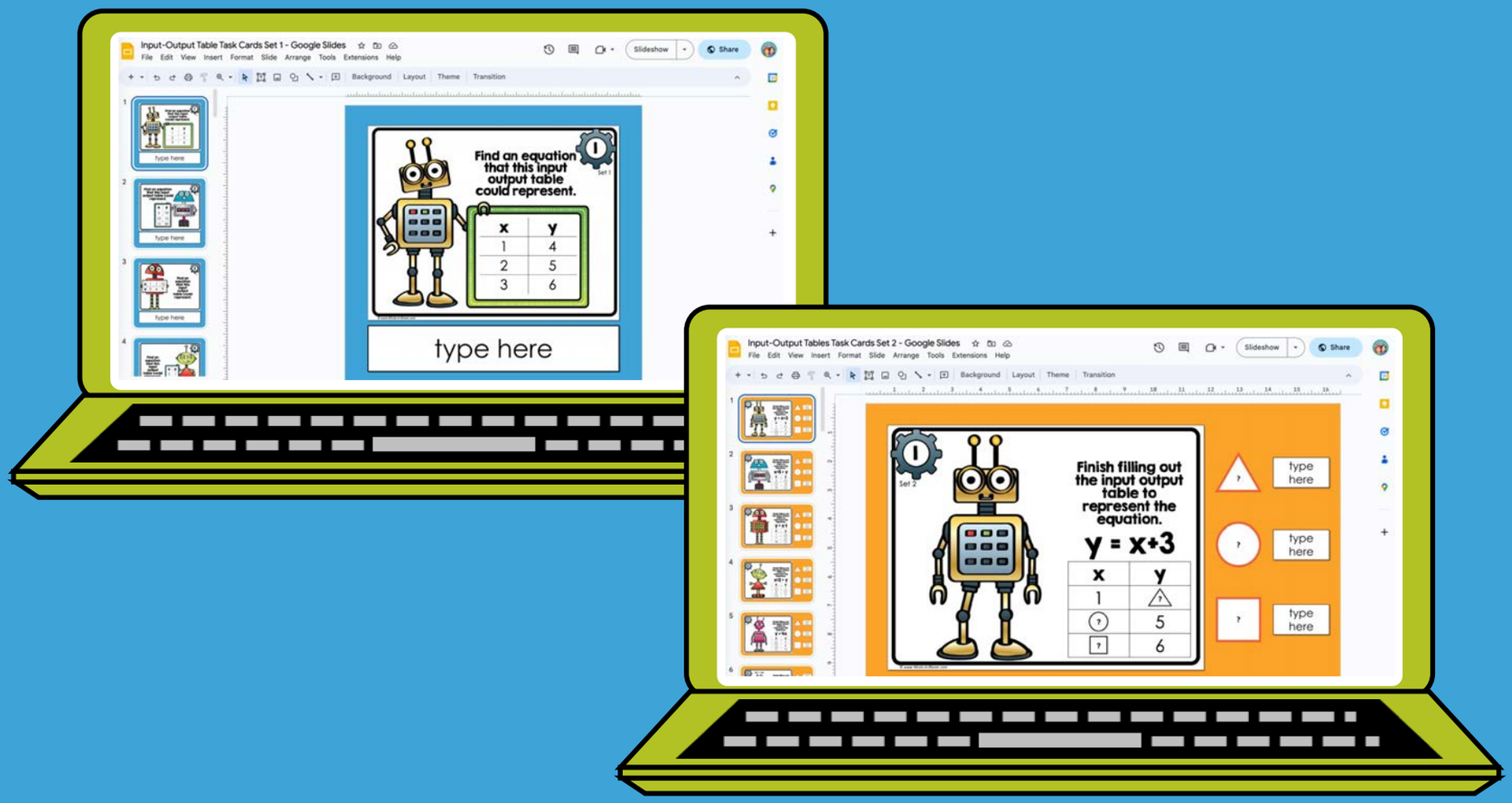

GOOGLE SLIDES

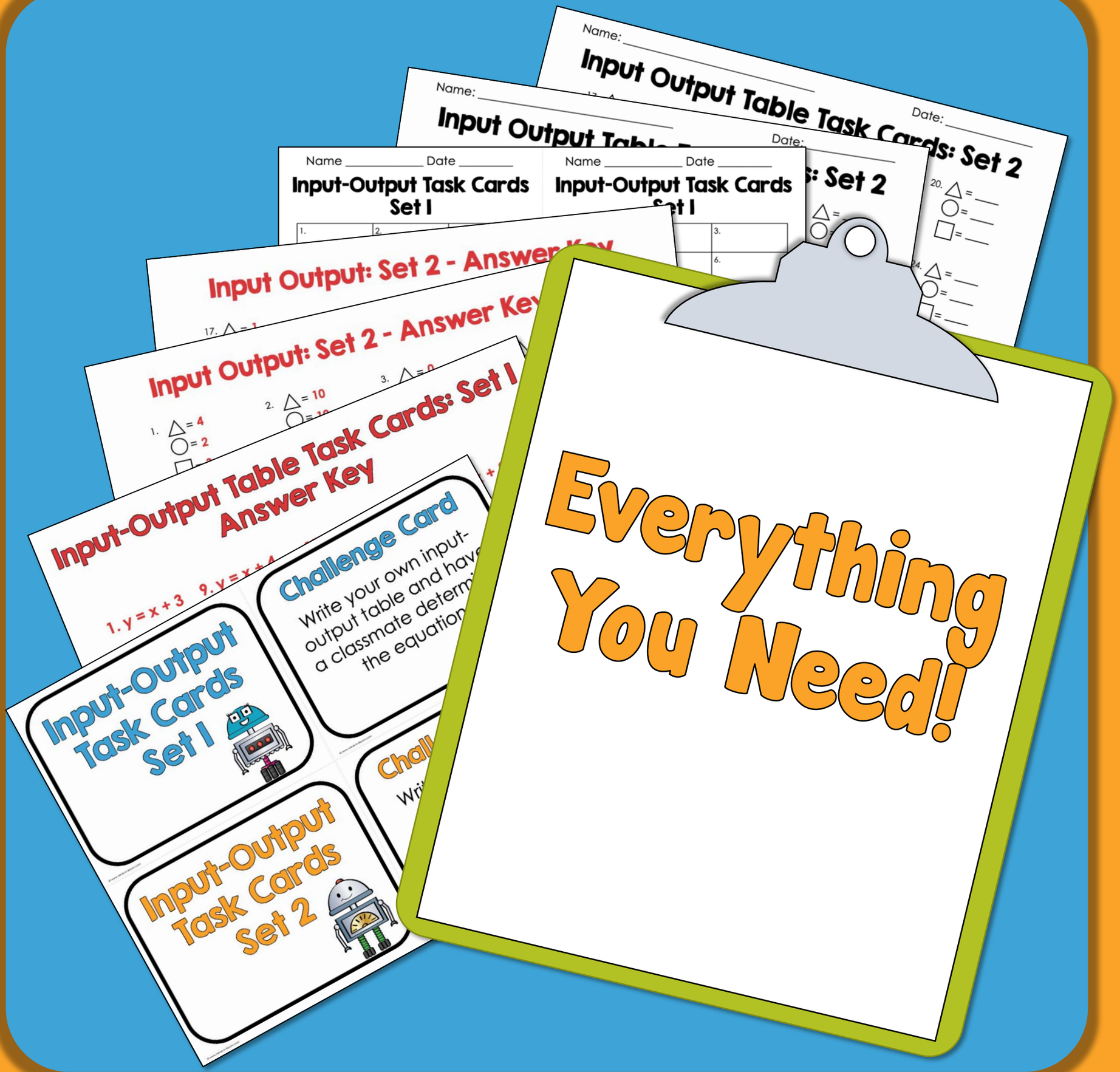
Everything You Need!
Input Output Table Task Cards: Set 2
Name:
Date:
Input-Output Task Cards Set I
Name
Date
Input Output: Set 2 - Answer Key
Input Output: Set 2 - Answer Key
Input-Output Table Task Cards: Set I Answer Key
1. y = x + 3
Challenge Card
Write your own input-output table and have a classmate determine the equation
Input-Output Task Cards Set I
Input-Output Task Cards Set 2

Set 1

29 Set 1

Find an equation that this input output table could represent.

x	y
1	6
2	18
3	30

30 Set 1

Find an equation that this input output table could represent.

x	y
4	17
7	29
13	53

31 Set 1

Find an equation that this input output table could represent.

x	y

32 Set 1

Find an equation that this input

Set 2

29 Set 2

Finish filling out the input output table to represent the equation.

$y = 12x-6$

x	y
1	?
?	18
?	30

30 Set 2

Finish filling out the input output table to represent the equation.

$y = 4x+1$

x	y
?	17
7	?
?	53

Finish filling out the input output table to represent the equation.

$6x+2 = y$

x	y
2	?
6	?
9	?

32 Set 2

Finish filling out the input output table to represent the equation.

$y = 11x-10$

x	y
?	12
3	?
5	?

Check out our 5-STAR RATINGS!

★★★★★

Click PREVIEW to learn more!

PREVIEW